Nom:_____

Data:_____

Anterior- posterior

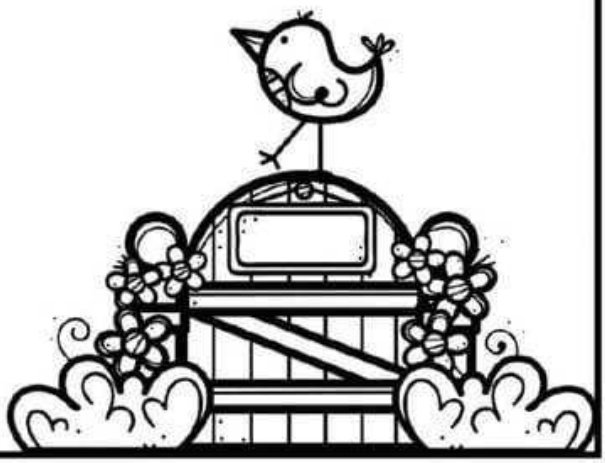

	5	

	2	

	3	

	7	

	4	

	6	

	9	

uno menos		uno más
	8	

LIVEWORKSHEETS

Nom:_____

Data:_____

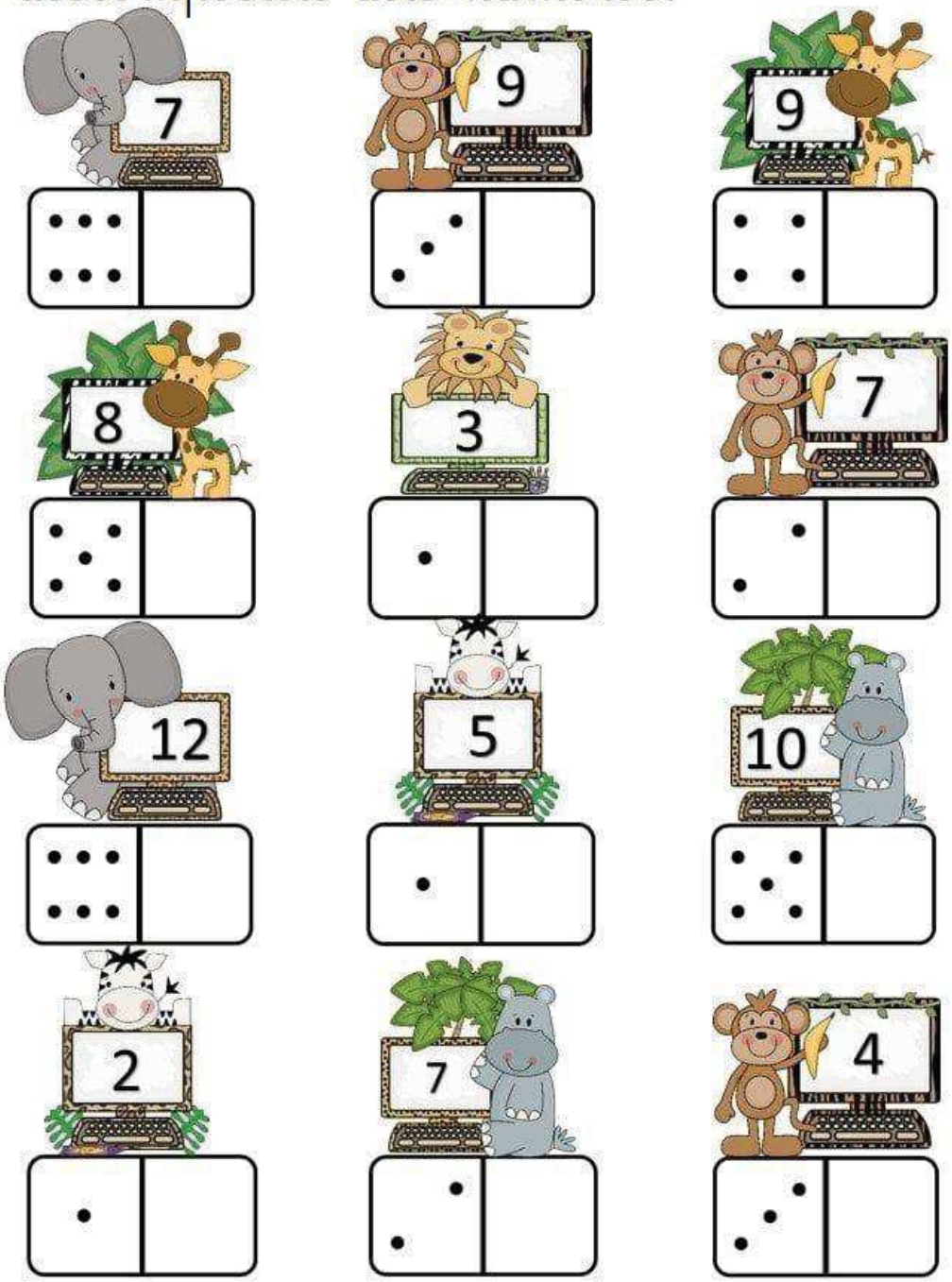

Completa les peces del dominó amb la descomposició dels números.

Nom:_____

Data:_____

Troba les 7 diferències

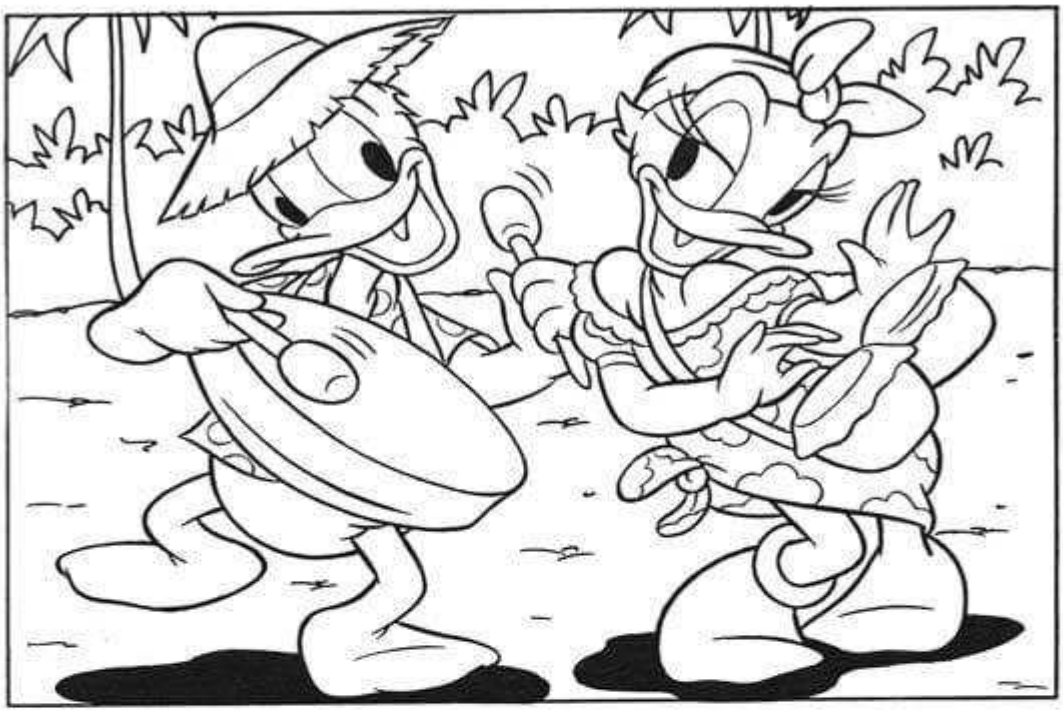

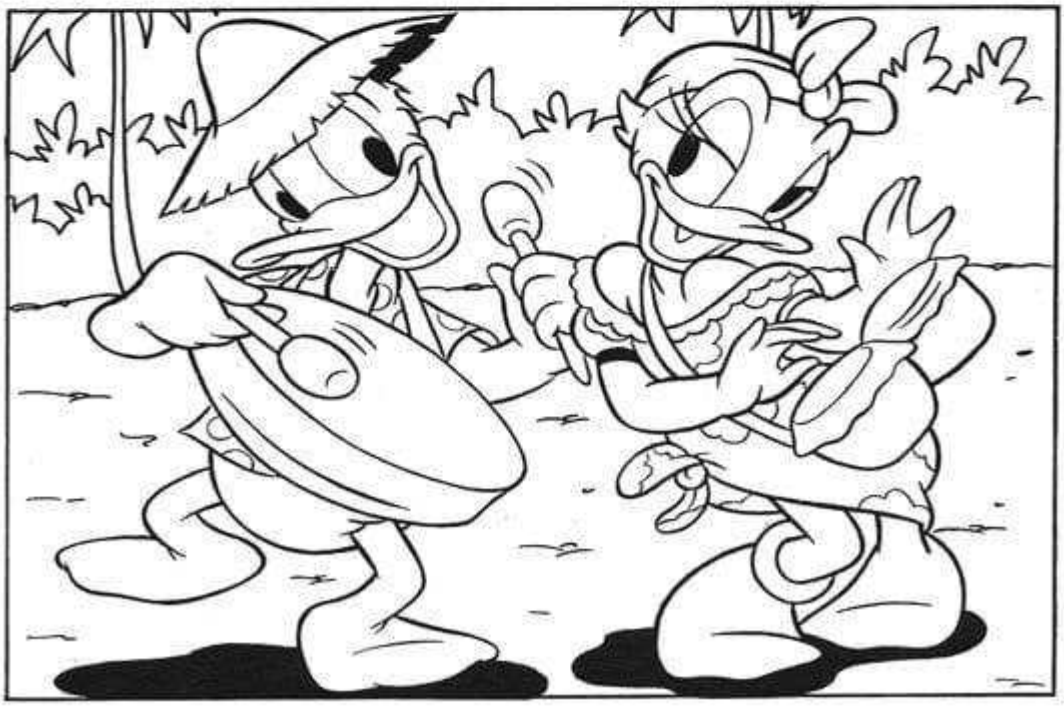

Nom:_____

Data:_____

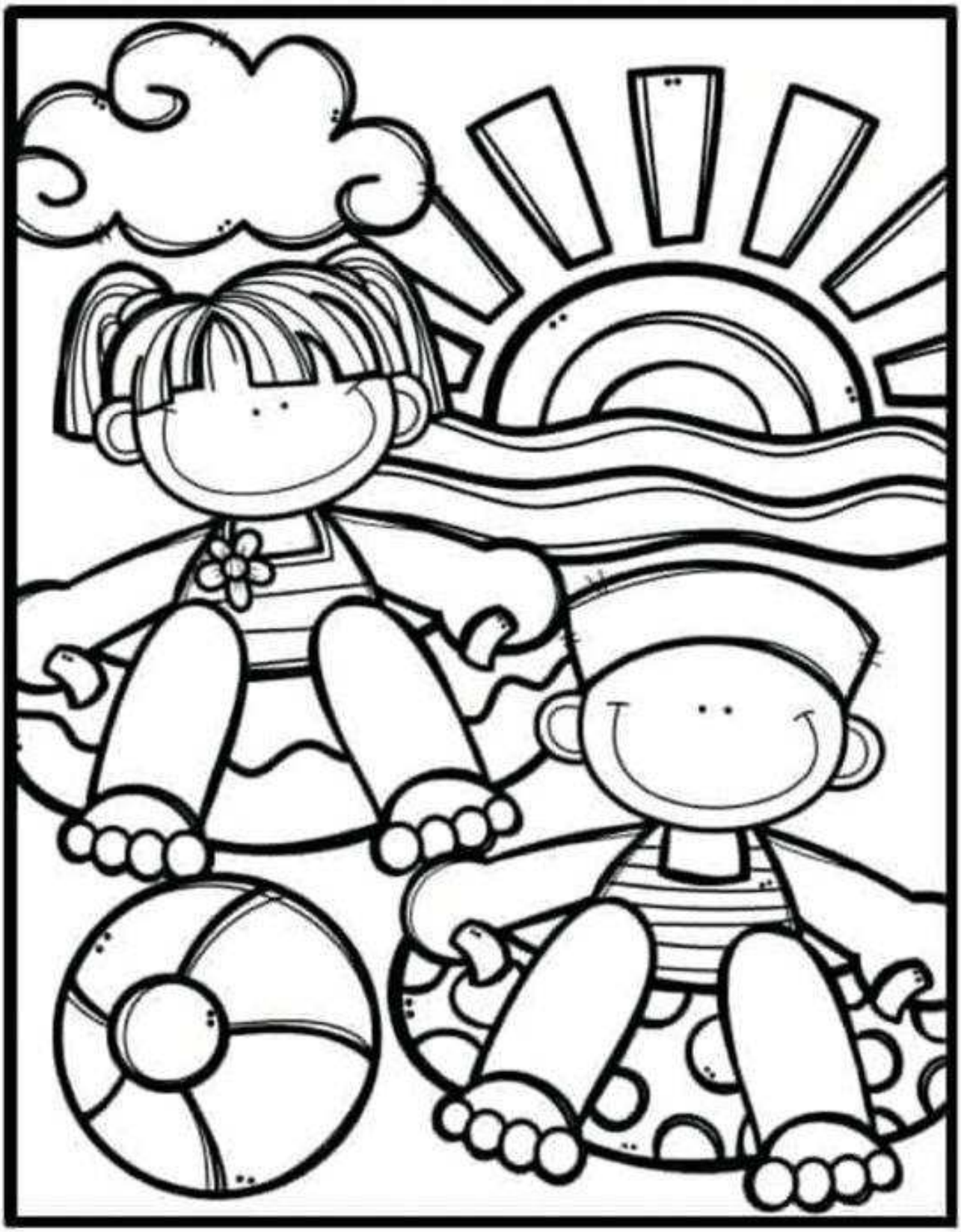

Pintar amb aquarel·les.

Nom:_____

Data:_____

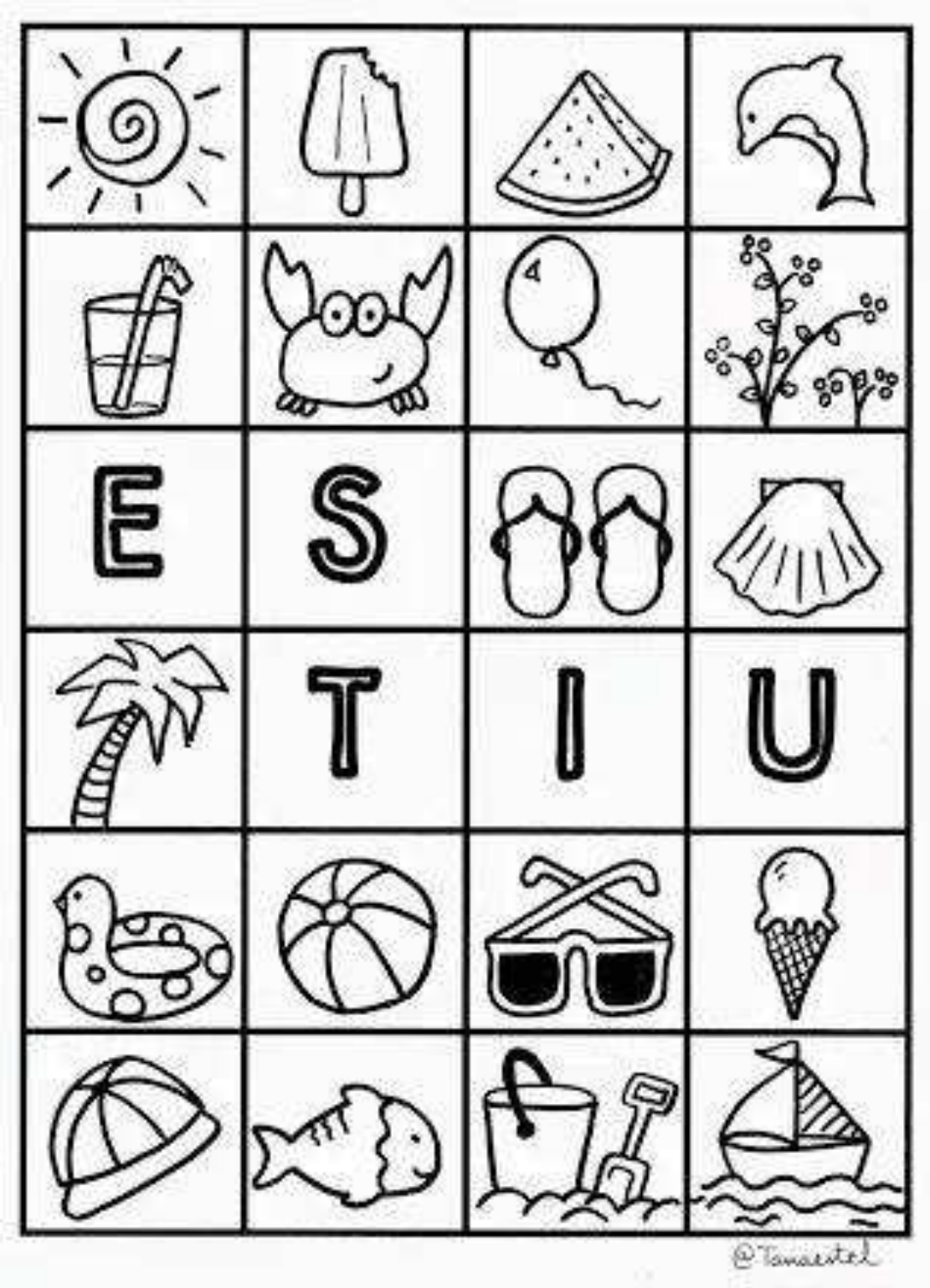

Pintar amb colors.

Nom:_____

Data:_____

Fem sèries

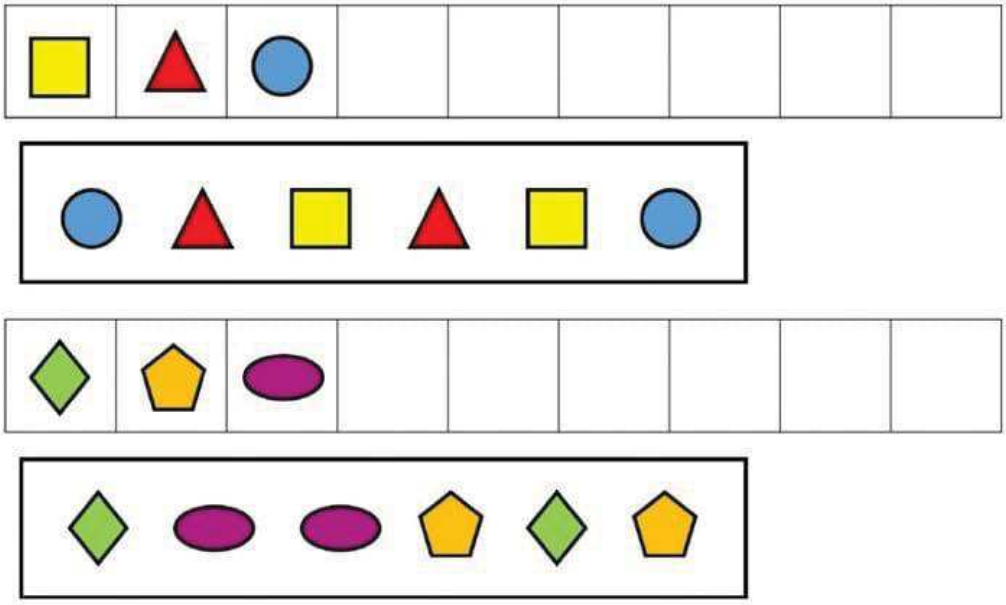

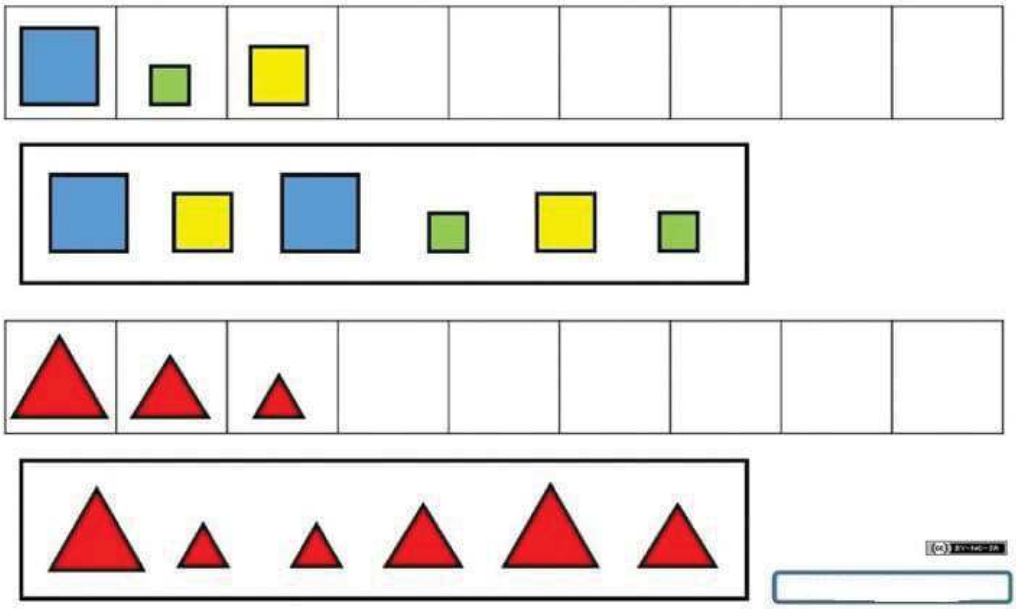

LIVEWORKSHEETS

Nom:_____

Data:_____

Sudoku

	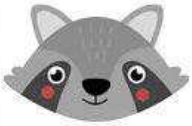		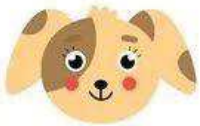
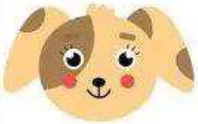	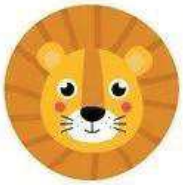	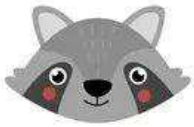	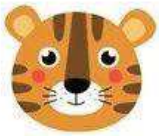
	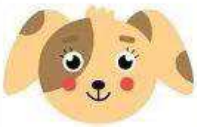	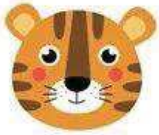	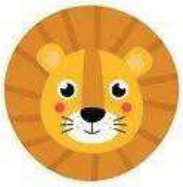
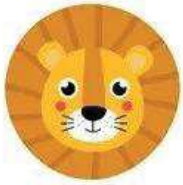	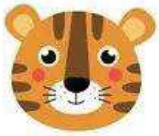		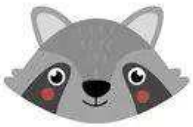

Actividades de Infantil y Primaria

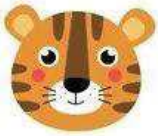	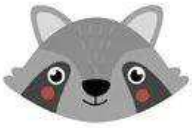	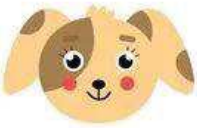	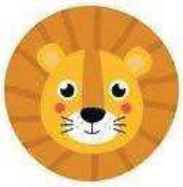

Nom:_____

Data:_____

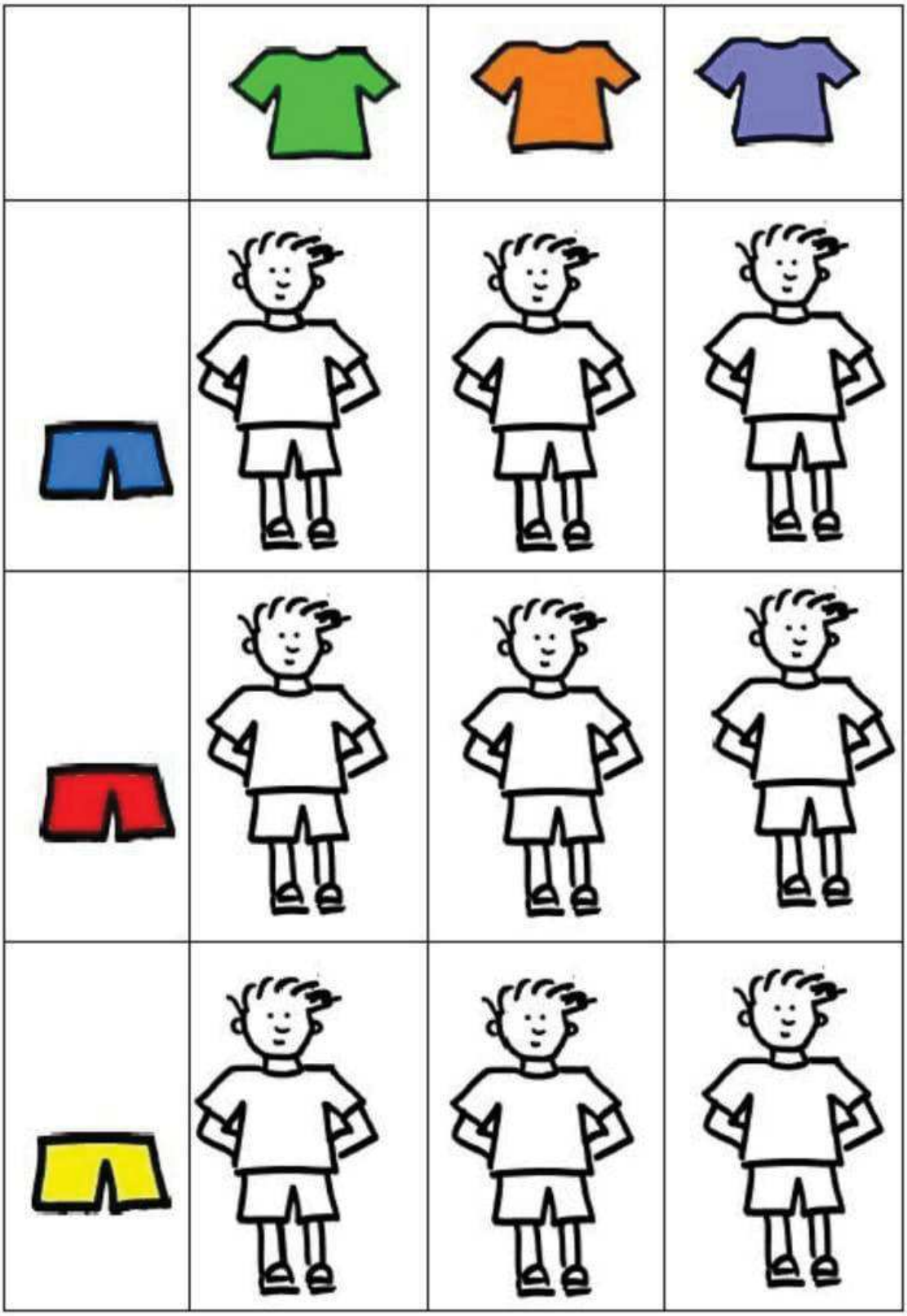

Quadre de doble entrada.

Nom:_____

Data:_____

Resta.

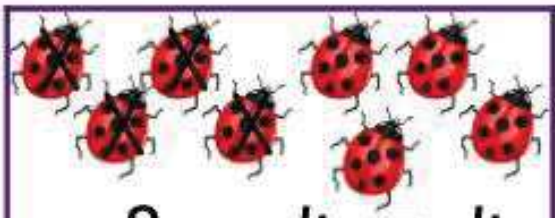 8 - 4 = 4	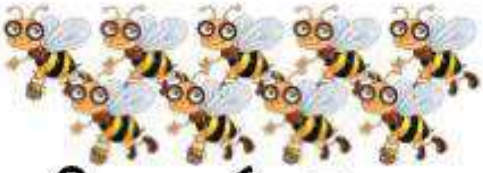 9 - 6 = ___
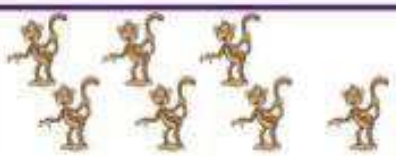 7 - 5 = ___	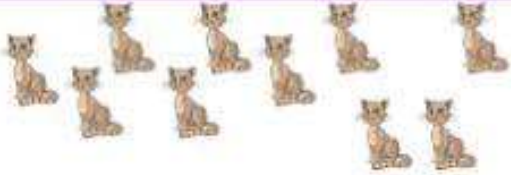 10 - 3 = ___
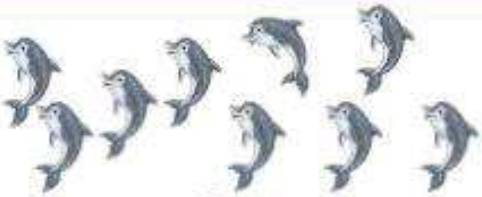 9 - 3 = ___	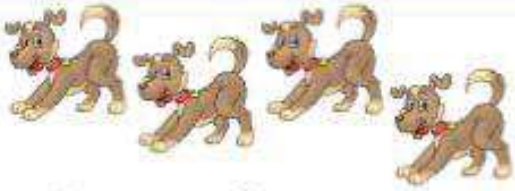 4 - 1 = ___
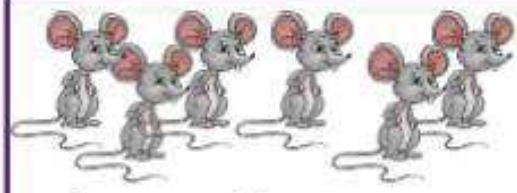 6 - 3 = ___	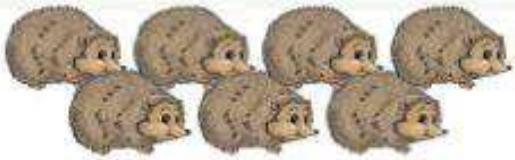 7 - 5 = ___
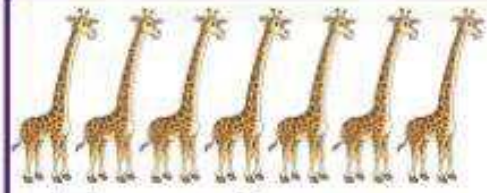 7 - 2 = ___	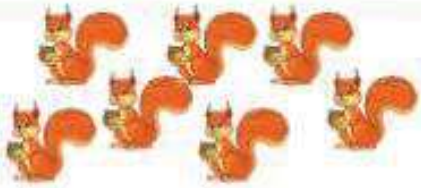 7 - 4 = ___
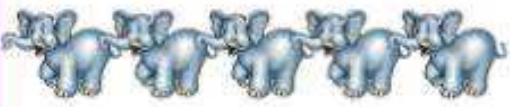 5 - 4 = _	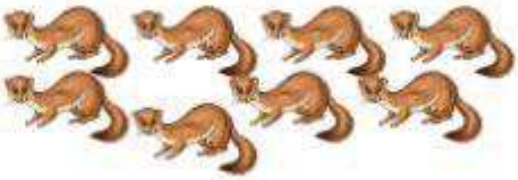 8 - 6 = ___

Nom		Data	

Escriu les paraules al seu lloc :

POAL	**PISCINA**	**PALA**
PILOTA	**TOVALLOLA**	**XANCLES**
OMBREL·LA	**RASCLET**	**BANYADOR**

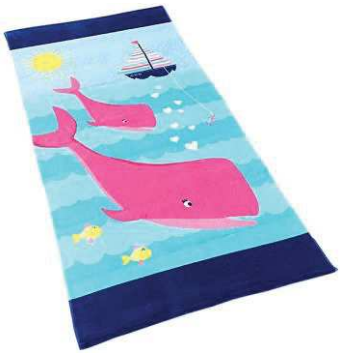	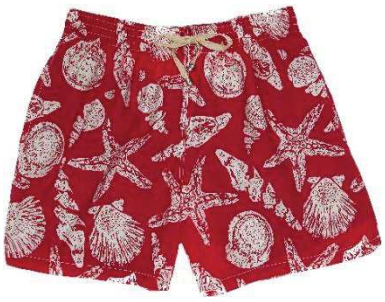	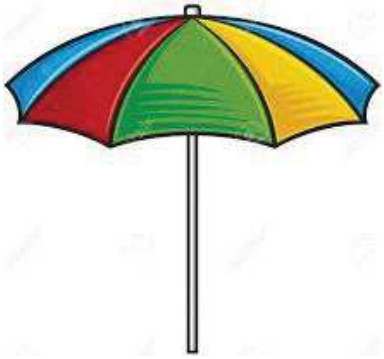
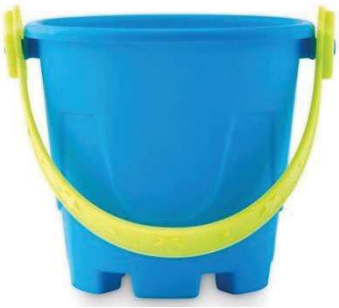	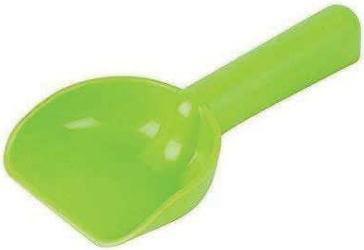	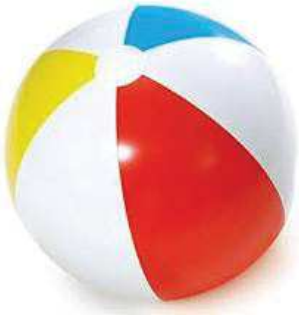
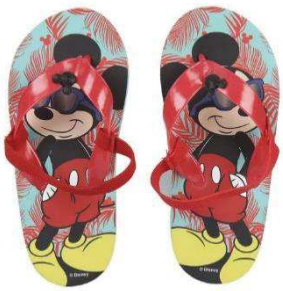	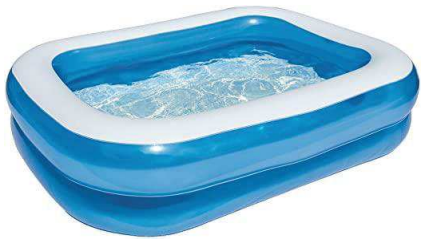	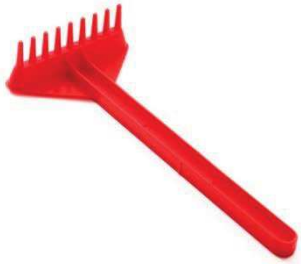